# AP® Physics C: Electricity and Magnetism 2014 Scoring Guidelines

© 2014 The College Board. College Board, Advanced Placement Program, AP, AP Central, and the acorn logo are registered trademarks of the College Board.
Visit the College Board on the Web: www.collegeboard.org.
AP Central is the official online home for the AP Program: apcentral.collegeboard.org.

## Question 1

**15 points total** | **Distribution of points**

(a) 3 points

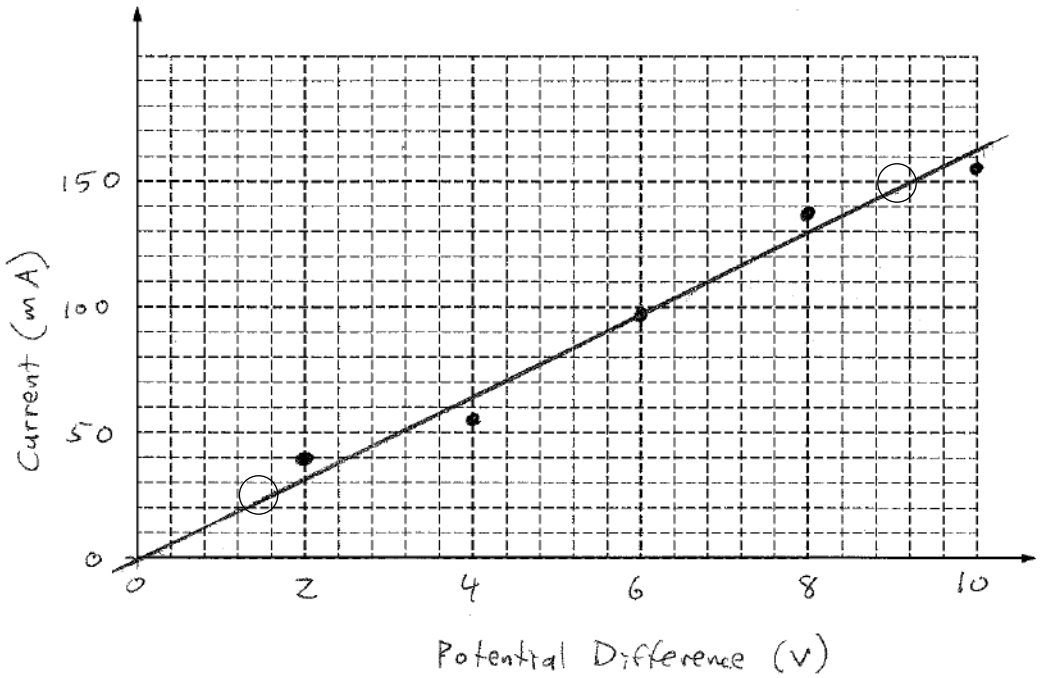


For labeling both axes with proper variables and units, and using appropriate linear scales for both axes — 1 point

For properly plotting the data points — 1 point

For drawing a reasonable best-fit straight line — 1 point

(b) 3 points

For calculating a slope using points on the line drawn in part (a), not data points unless they are on that line — 1 point

$$m = \frac{\Delta I}{\Delta V} = \frac{(150 - 25\ ) \times 10^{-3}\ \text{A}}{(9.2 - 1.6)\ \text{V}} = 0.0164\ \text{A/V}$$

For correctly relating the slope to the resistance — 1 point

$$V = IR$$

$$I = \frac{V}{R} = \frac{1}{R}V$$

$$\text{slope} = \frac{1}{R}$$

$$R = \frac{1}{\text{slope}} = \frac{1}{(0.0164\ \text{A/V})}$$

For an answer with correct units consistent with the calculated slope — 1 point

$$R = 61\ \Omega$$

Note: linear regression yields a slope of $0.01565\ \text{A/V}$ and an answer of

$$R = 63.9\ \Omega$$

© 2014 The College Board.
Visit the College Board on the Web: www.collegeboard.org.

**Question 1 (continued)**

**Distribution of points**

(c) 2 points

For substituting the answer from part (b) into a correct equation to solve for $R_1$ — 1 point

For recognizing that $R_2$ and $R_3$ are in series — 1 point

$$\frac{1}{R_T} = \frac{1}{R_1} + \frac{1}{R_2 + R_3}$$

$$\frac{1}{R_1} = \frac{1}{(R_T)} - \frac{1}{(R_2 + R_3)} = \frac{1}{(61\ \Omega)} - \frac{1}{(50\ \Omega + 50\ \Omega)} = 0.0064/\Omega$$

$$R_1 = 156\ \Omega$$

(d) 2 points

For using a correct equation to solve for $I_2$ — 1 point

$$I_2 = \frac{V}{R_2 + R_3}$$

Substitute values

$$I_2 = \frac{(12\ \text{V})}{(50\ \Omega + 50\ \Omega)}$$

For a correct answer with units — 1 point

$$I_2 = 0.12\ \text{A}$$

(e) i. 1 point

For substituting proper values into a correct equation to solve for $I_2$ — 1 point

$$I_2 = \frac{V}{R_2} = \frac{(12\ \text{V})}{(50\ \Omega)}$$

$$I_2 = 0.24\ \text{A}$$

ii. 2 points

For selecting "Less than" — 1 point

For a correct justification — 1 point

Example: After a long time, the capacitor is completely charged and there is no current in the capacitor branch because the voltage across the capacitor is equal to the battery voltage, so there is no current through or voltage drop across $R_2$.

Note: If the wrong choice is selected, then no credit is given .

© 2014 The College Board.
Visit the College Board on the Web: www.collegeboard.org.

**Question 1 (continued)**

| | | **Distribution of points** |
|---|---|---|
| (f) | 2 points | |
| | For selecting "Equal to" | 1 point |
| | For a correct justification | 1 point |

Examples:

Immediately after the switch is closed, the uncharged capacitor has no resistance to current or it acts like a wire. Therefore it does not affect the current through $R_2$.

The mathematical calculation in part (e)i does not depend on the value of $C$ so changing the capacitance has no effect.

Note: If the wrong choice is selected, then no credit can be earned.

© 2014 The College Board.
Visit the College Board on the Web: www.collegeboard.org.

## Question 2

**15 points total** | **Distribution of points**

(a) 2 points

| | Position of Right End of Loop | | | |
|---|---|---|---|---|
| Speed of Loop | $L < x < 2L$ | $2L < x < 3L$ | $3L < x < 4L$ | $4L < x < 5L$ |
| Increases | | | | |
| Decreases | ✓ | | ✓ | |
| Stays the same | | ✓ | | ✓ |

For selecting "Decreases" in the 1st and 3rd columns — 1 point
For selecting "Stays the same" in the 2nd and 4th columns — 1 point

(b) 4 points

For using a correct equation to solve for the emf — 1 point

$$\mathcal{E} = -\frac{d\phi}{dt}$$

For a clear indication that the area is changing — 1 point

$$|\mathcal{E}| = B\frac{dA}{dt} \text{ or } |\mathcal{E}| = B\ell v$$

Note: since the question asks for a magnitude, students are not penalized for excluding the minus sign for the emf.

For relating emf and current — 1 point

$$I = \frac{V}{R} = \frac{\mathcal{E}}{R}$$

For a correct expression for the current — 1 point

$$I = \frac{BLv_0}{4R}$$

(c) 2 points

For selecting "Counterclockwise" — 1 point
For a correct justification — 1 point
Examples:
As the loop enters the magnetic field, more of its area is in a magnetic field directed into the page. According to Lenz' law, this increase in flux will create a current with an opposing magnetic field that will be out of the page. Thus, the current must be counterclockwise.
As the loop enters the magnetic field, the combination of magnetic and electric forces on the charges in the right side of the loop will create a potential difference at the right side with the top being positive. This will cause the current to flow in a counterclockwise direction.
Note: If the wrong choice is selected, then no credit can be earned.


© 2014 The College Board.
Visit the College Board on the Web: www.collegeboard.org.

**Question 2 (continued)**

| | | **Distribution of points** |
|---|---|---|
| (d) | 4 points | |
| | For a correct statement of Newton's second law<br>$F = ma$ | 1 point |
| | For using a correct expression for the magnetic force<br>$F = I\ell B$ | 1 point |
| | For substitution of variables into a correct expression for the net force, including a substitution for $I$ consistent with the answer from part (b)<br>$a = -\dfrac{B\left(\dfrac{BL\upsilon}{4R}\right)(L/4)}{m}$<br>$a = -\dfrac{B^2L^2\upsilon}{16mR}$ | 1 point |
| | For substituting $d\upsilon/dt$ for $a$<br>$\dfrac{d\upsilon}{dt} = -\dfrac{B^2L^2\upsilon}{16mR}$ | 1 point |
| (e) | 3 points | |
| | For selecting "Left" | 1 point |
| | For correctly stating that a clockwise current will be induced in the loop | 1 point |
| | For correctly applying the right hand rule to the current, field, and resulting force on the loop | 1 point |

Example: As the loop is leaving the field, the magnetic flux in the loop is decreasing. According to Lenz' law, a clockwise current is induced to oppose the change, which creates a magnetic field into the page. In the left end of the loop the current is up. By the right hand rule, the fingers point up in the direction of the current, the fingers cross into the direction of the magnetic field (into the page), and the thumb points left in the direction of the force.

Note: If the wrong choice is selected, then no credit can be earned.

© 2014 The College Board.
Visit the College Board on the Web: www.collegeboard.org.

## Question 3

**15 points total** | **Distribution of points**

(a)

i. 2 points

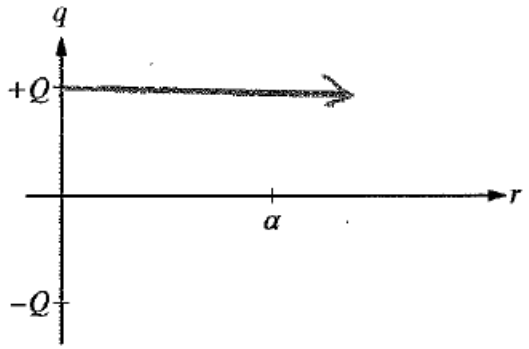


| | |
|---|---|
| For a graph that starts at $q = +Q$ | 1 point |
| For a horizontal line (at $q = +Q$) | 1 point |

ii. 3 points

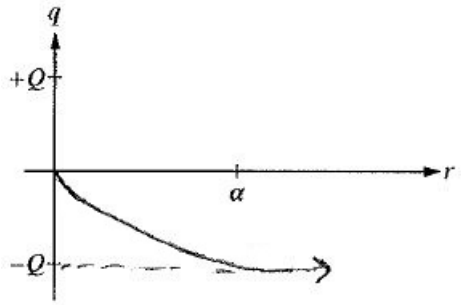


| | |
|---|---|
| For a graph that starts at $q = 0$ for $r = 0$ | 1 point |
| For a concave upward curve in the 4th quadrant between $r = 0$ and $r = \alpha$ | 1 point |
| For a graph that approaches $-Q$ at $r = \alpha$ and equals $-Q$ beyond that point | 1 point |

(b) 2 points

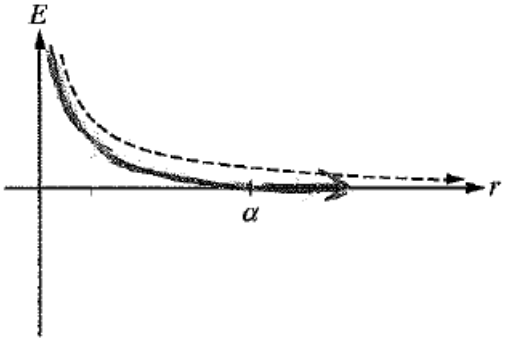


| | |
|---|---|
| For a graph that is decreasing and between the dashed curve and the x-axis | 1 point |
| For a graph that goes to zero at $r = \alpha$ and is zero beyond that point | 1 point |


© 2014 The College Board.
Visit the College Board on the Web: www.collegeboard.org.

**Question 3 (continued)**

**Distribution of points**

(c)

i. 3 points

For stating and using Gauss's law in any form — 1 point

$$\oint E \bullet dA = \frac{q_{enc}}{\varepsilon_0}$$

For indicating that $q_{enc} = 0$ — 1 point

For correctly stating that the electric field is zero — 1 point

ii. 4 points

For indicating the need to integrate with respect to volume to find the negative charge enclosed — 1 point

$$q_{neg} = \int \rho(r)\,dV$$

Substitute and integrate with appropriate limits

$$q_{neg} = \int_0^r -\frac{\beta}{r^2} e^{-r/\alpha}\left(4\pi r^2\right)dr = 4\pi\beta\int_0^r -e^{-r/\alpha}\,dr$$

$$q_{neg} = -4\pi\beta\alpha\left[-e^{-r/\alpha}\right]_0^r$$

For a correct expression for negative charge as a function of distance $r$ — 1 point

$$q_{neg} = -4\pi\beta\alpha\left(1 - e^{-r/\alpha}\right) \quad \text{or} \quad q_{neg} = 4\pi\beta\alpha\left(e^{-r/\alpha} - 1\right)$$

For including the $+Q$ when substituting for $q_{enc}$ — 1 point

For correct substitution for the surface area of a sphere — 1 point

$$E\left(4\pi r^2\right) = \frac{q_{enc}}{\varepsilon_0} = \frac{Q - 4\pi\beta\alpha\left(1 - e^{-r/\alpha}\right)}{\varepsilon_0}$$

$$E = \frac{1}{4\pi\varepsilon_0 r^2}\left[Q - 4\pi\beta\alpha\left(1 - e^{-r/\alpha}\right)\right]$$

(d) 1 point

For correctly stating or implying that $\alpha$ is the radius of the atom or the radius of the electron cloud — 1 point

© 2014 The College Board.
Visit the College Board on the Web: www.collegeboard.org.